Count the Ratites

Count the Ratites and draw a line to the correct number

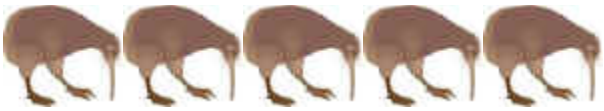 Kiwis	1
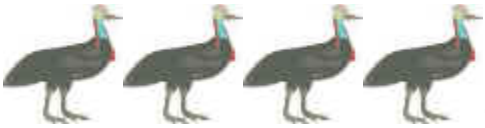 Cassowaries	2
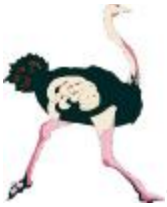 Ostrich	3
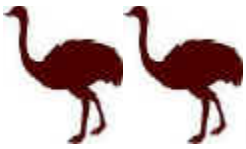 Rheas	4
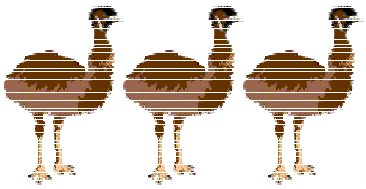 Emus	5